Section 2.1
Examining Numerical Data

Stats 7 Summer Session II 2022

Scatterplot

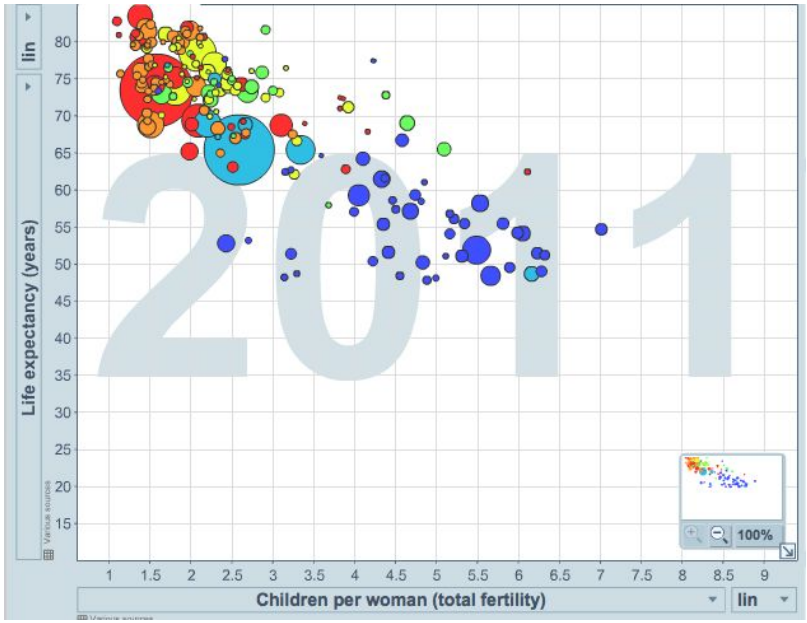

Scatterplots are useful for visualizing the relationship between two numerical variables.

Do life expectancy and total fertility appear to be *associated* or *independent*?

They appear to be linearly and negatively associated: as fertility increases, life expectancy decreases.

For a woman with with two children, what is a reasonable estimate for her life expectancy?

Anywhere between 65 and 80 years based on the sample.

http://www.gapminder.org/world

Dot Plots

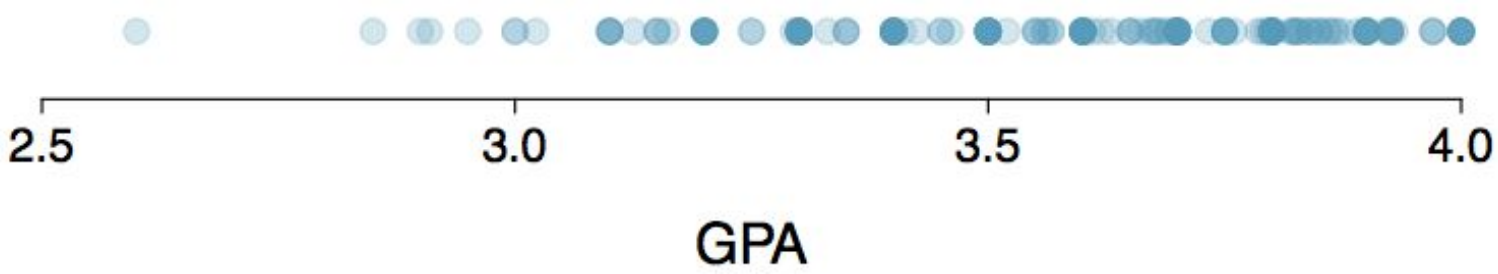

Useful for visualizing one numerical variable. Darker colors represent areas where there are more observations.

How would you describe the distribution of GPAs in this data set? Make sure to say something about the center and range of this distribution.

The data appear to be concentrated around 3.6 and range from approximately 2.6 to 4.0.

Dot Plots & Mean

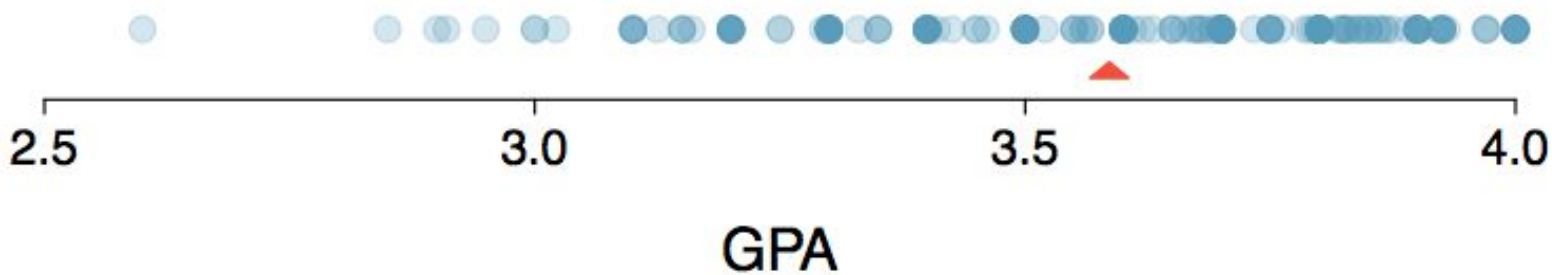

The *mean*, also called the *average* (marked with a triangle in the above plot), is one way to measure the center of a *distribution* of data.

The mean GPA is 3.59.

Mean

The *sample mean*, denoted as $\bar{x}$, can be calculated as

$$\bar{x} = \frac{x_1 + x_2 + \cdots + x_n}{n},$$

where x_1, x_2, ..., x_n represent the *n* observed values.

The *population mean* is also computed the same way but is denoted as μ. It is often not possible to calculate μ since population data are rarely available.

The sample mean is a *sample statistic*, and serves as a *point estimate* of the population mean. This estimate may not be perfect, but if the sample is good (representative of the population), it is usually a pretty good estimate.

Stacked Dot Plot

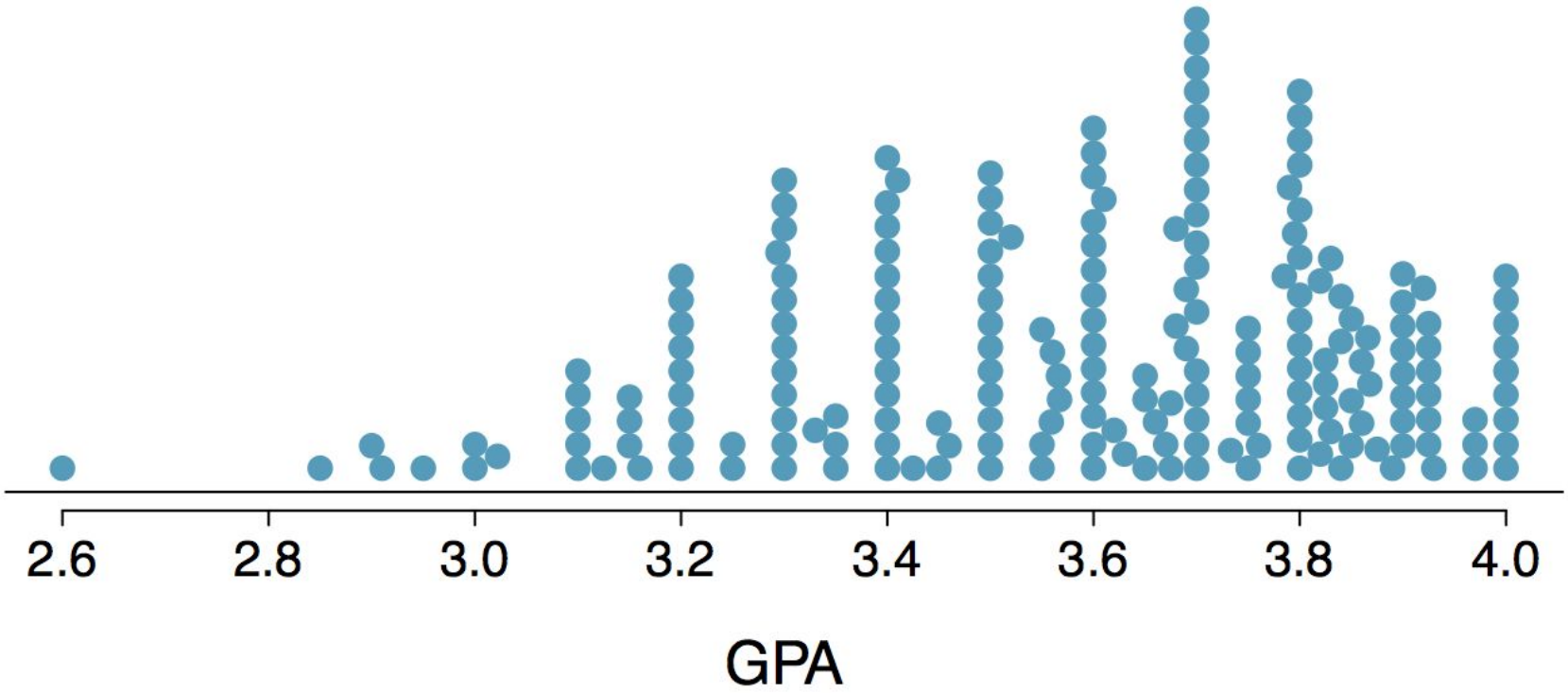

Higher bars represent areas where there are more observations, makes it a little easier to judge the center and the shape of the distribution.

Histograms - Extracurricular Hours

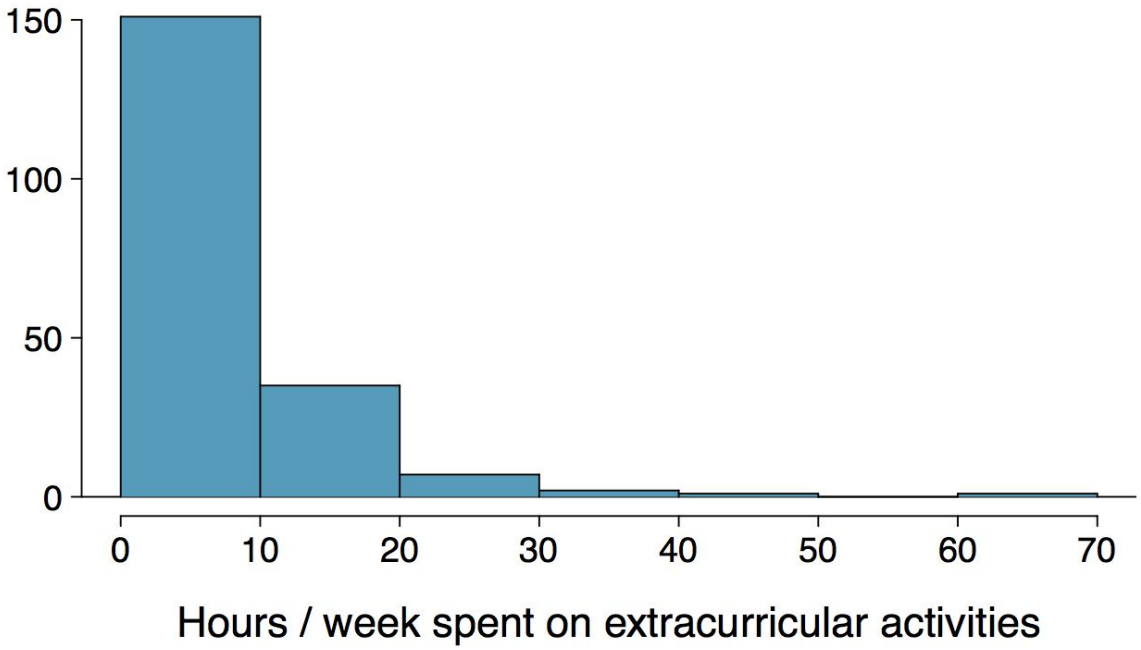

- Histograms provide a view of the *data density*. Higher bars represent where the data are relatively more common.
- Histograms are especially convenient for describing the *shape* of the data distribution.
- The chosen *bin width* can alter the story the histogram is telling.

Bin Width

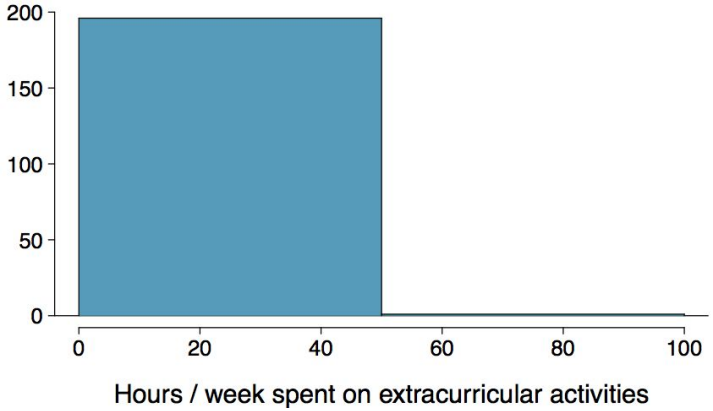

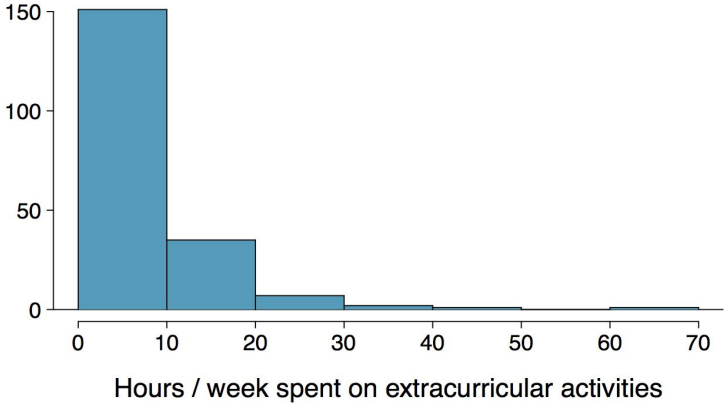

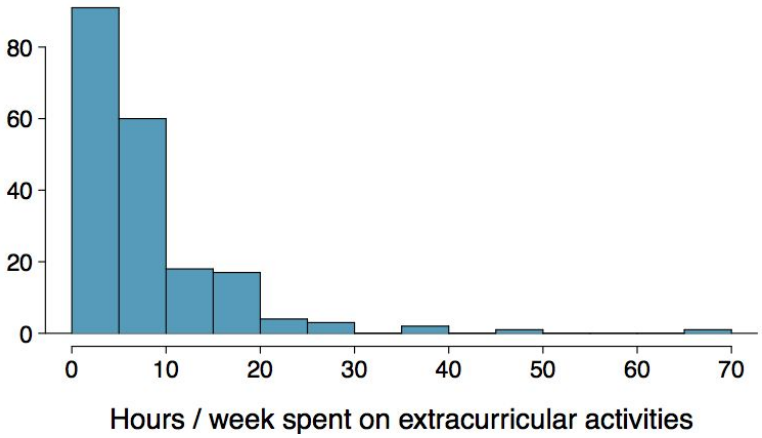

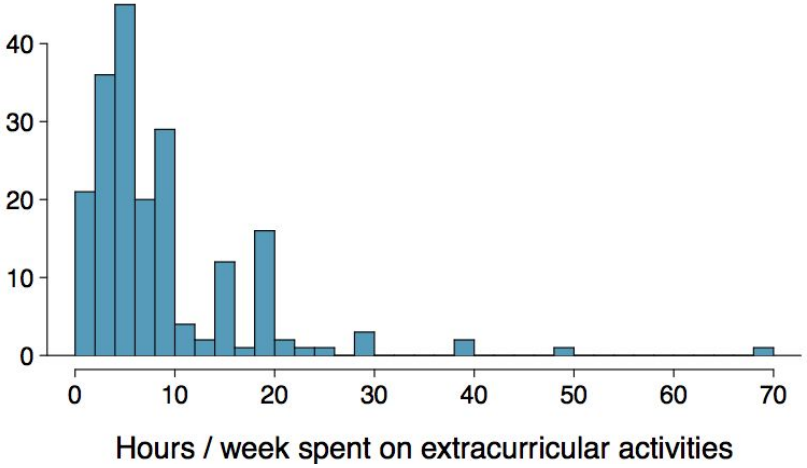

Which one(s) of these histograms are useful? Which reveal too much about the data? Which hide too much?

Shape of a Distribution: Modality

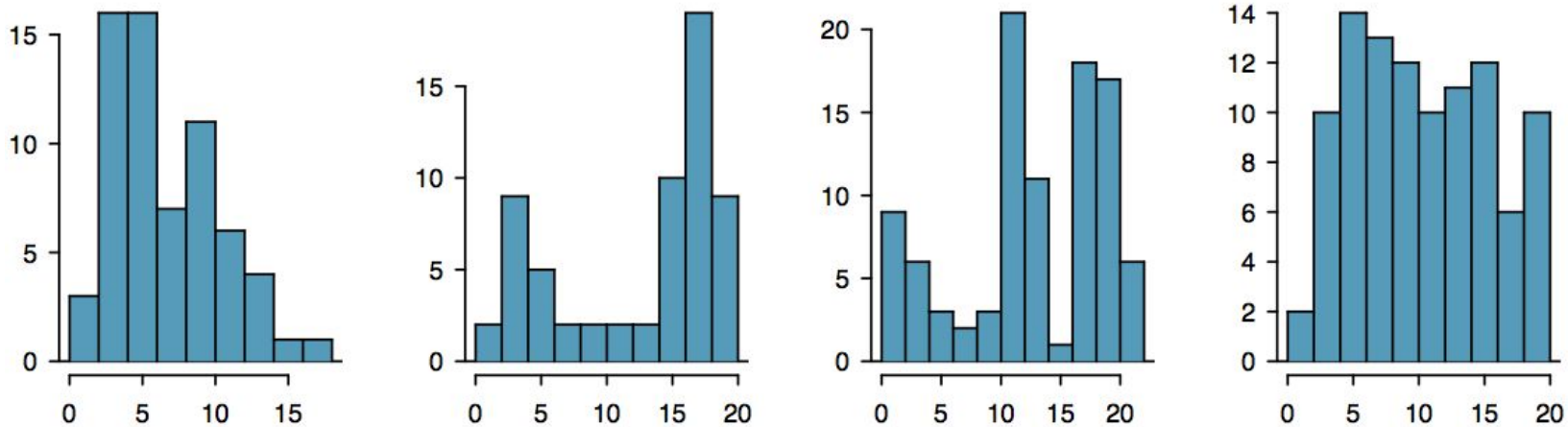

Does the histogram have a single prominent peak (*unimodal*), several prominent peaks (*bimodal/multimodal*), or no apparent peaks (*uniform*)?

Note: In order to determine modality, step back and imagine a smooth curve over the histogram -- imagine that the bars are wooden blocks and you drop a limp spaghetti over them, the shape the spaghetti would take could be viewed as a smooth curve.

Shape of a Distribution: Skewness

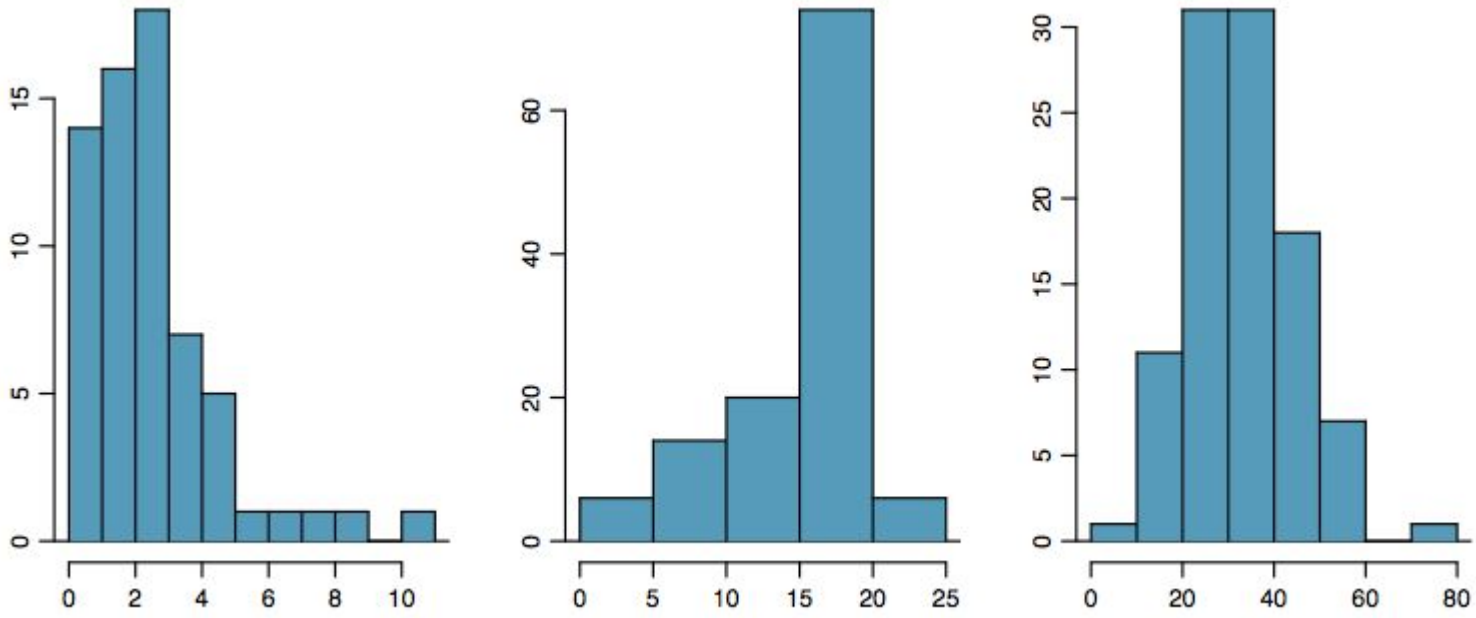

Is the histogram *right skewed*, *left skewed*, or *symmetric*?

Note: Histograms are said to be skewed to the side of the long tail.

Shape of a Distribution: Unusual Observations

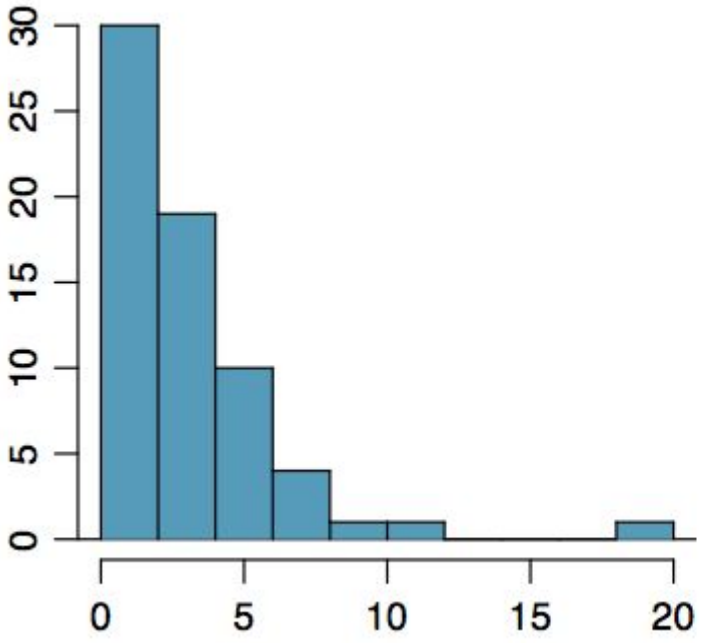

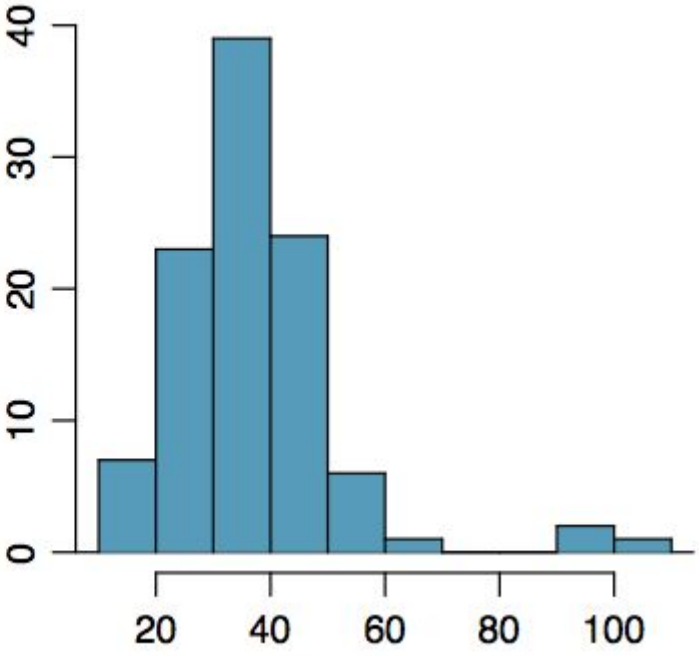

Are there any unusual observations or potential *outliers*?

Extracurricular activities

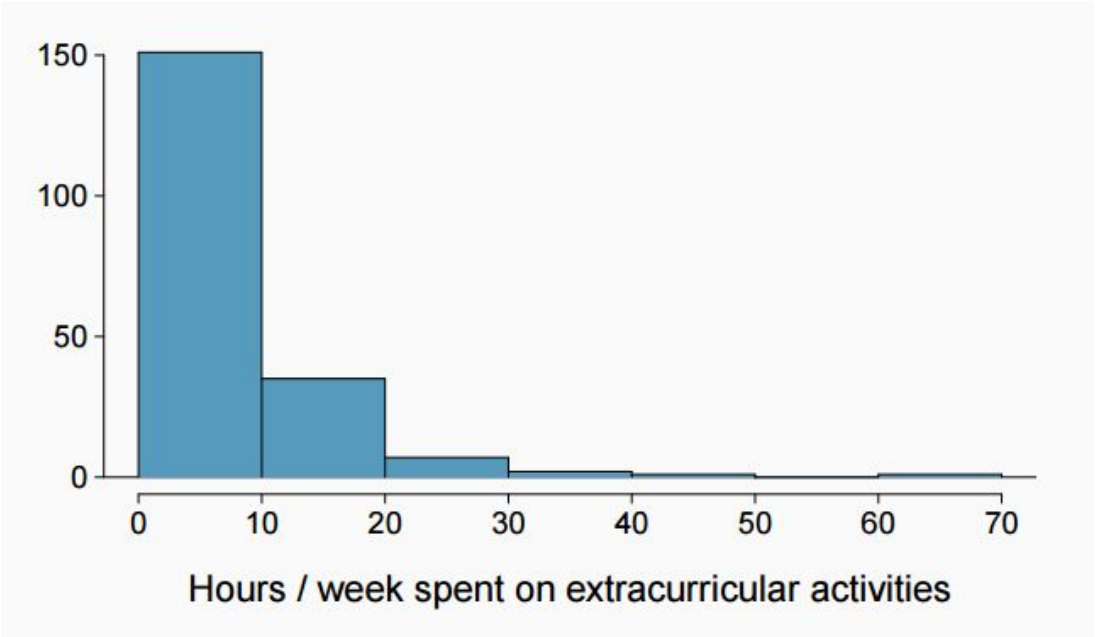

How would you describe the shape of the distribution of hours per week students spend on extracurricular activities?

Extracurricular activities

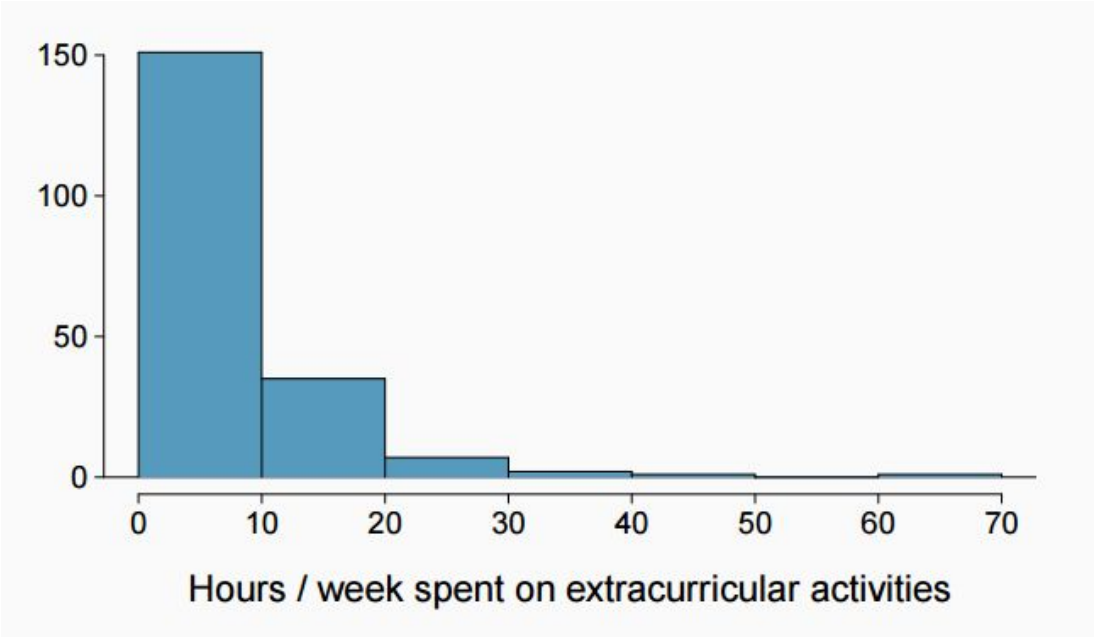

How would you describe the shape of the distribution of hours per week students spend on extracurricular activities?

Unimodal and right skewed, with a potentially unusual observation at 60 hours/week.

Commonly observed shapes of distributions

Modality

Commonly observed shapes of distributions

Modality

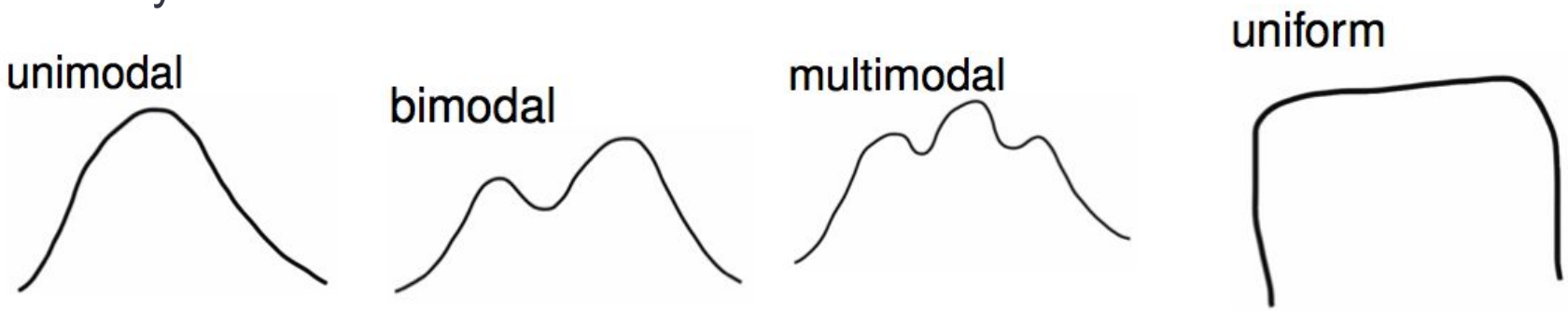

Skewness

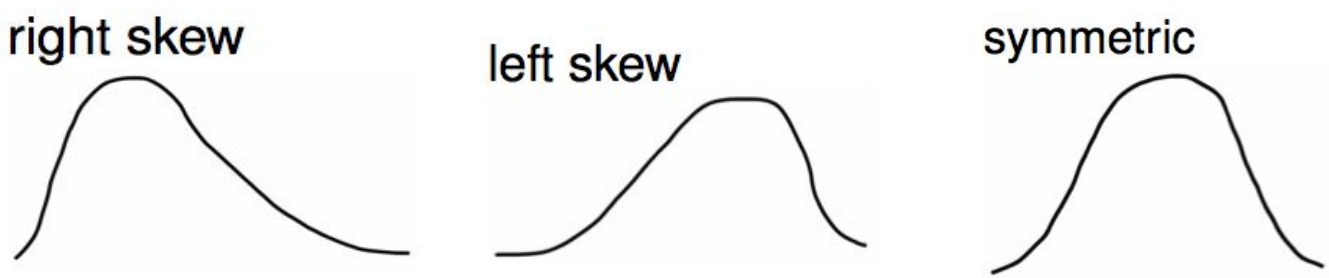

Practice

Which of these variables do you expect to be uniformly distributed?

(a) weights of adult females

(b) salaries of a random sample of people from North Carolina

(c) house prices

(d) birthdays of classmates (day of the month)

Practice

Which of these variables do you expect to be uniformly distributed?

(a) weights of adult females

(b) salaries of a random sample of people from North Carolina

(c) house prices

(d) birthdays of classmates (day of the month)

Variance

Variance is roughly the average squared deviation from the mean.

$$s^2 = \frac{\sum_{i=1}^{n}(x_i - \bar{x})^2}{n-1}$$

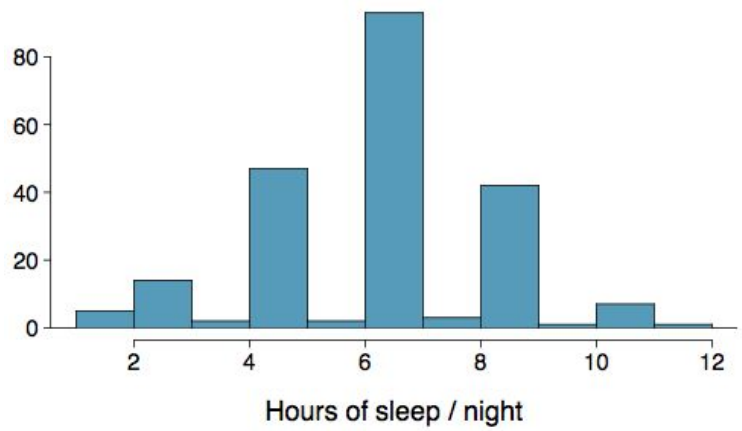

- The sample mean is $\bar{x} = 6.71$, and the sample size is n = 217.
- The variance of amount of sleep students get per night can be calculated as:

$$s^2 = \frac{(5-6.71)^2 + (9-6.71)^2 + \cdots + (7-6.71)^2}{217-1} = 4.11\ hours^2$$

Variance (cont.)

Why do we use the squared deviation in the calculation of variance?

- To get rid of negatives so that observations equally distant from the mean are weighed equally.
- To weigh larger deviations more heavily.

Standard Deviation

The *standard deviation* is the square root of the variance, and has the same units as the data.

$$s = \sqrt{s^2}$$

- The standard deviation of amount of sleep students get per night can be calculated as:

$$s = \sqrt{4.11} = 2.03 \ hours$$

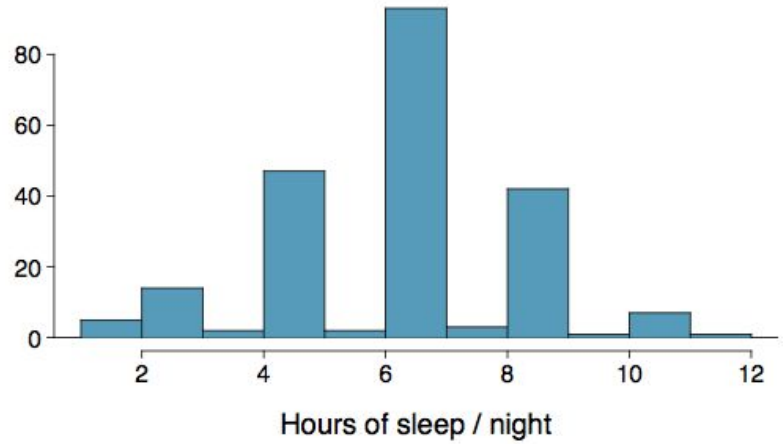

- We can see that all of the data are within 3 standard deviations of the mean.

Median

The *median* is the value that splits the data in half when ordered in ascending order.

$$0, 1, 2, 3, 4$$

If there are an even number of observations, then the median is the average of the two values in the middle.

$$0, 1, \underline{2, 3}, 4, 5 \rightarrow \frac{2+3}{2} = 2.5$$

Since the median is the midpoint of the data, 50% of the values are below it. Hence, it is also the 50th percentile.

Q1, Q3, and IQR

- The 25th percentile is also called the first quartile, *Q1*.
- The 50th percentile is also called the median.
- The 75th percentile is also called the third quartile, *Q3*.
- Between Q1 and Q3 is the middle 50% of the data. The range these data span is called the *interquartile range*, or the *IQR*.

$$IQR = Q3 - Q1$$

Box Plot

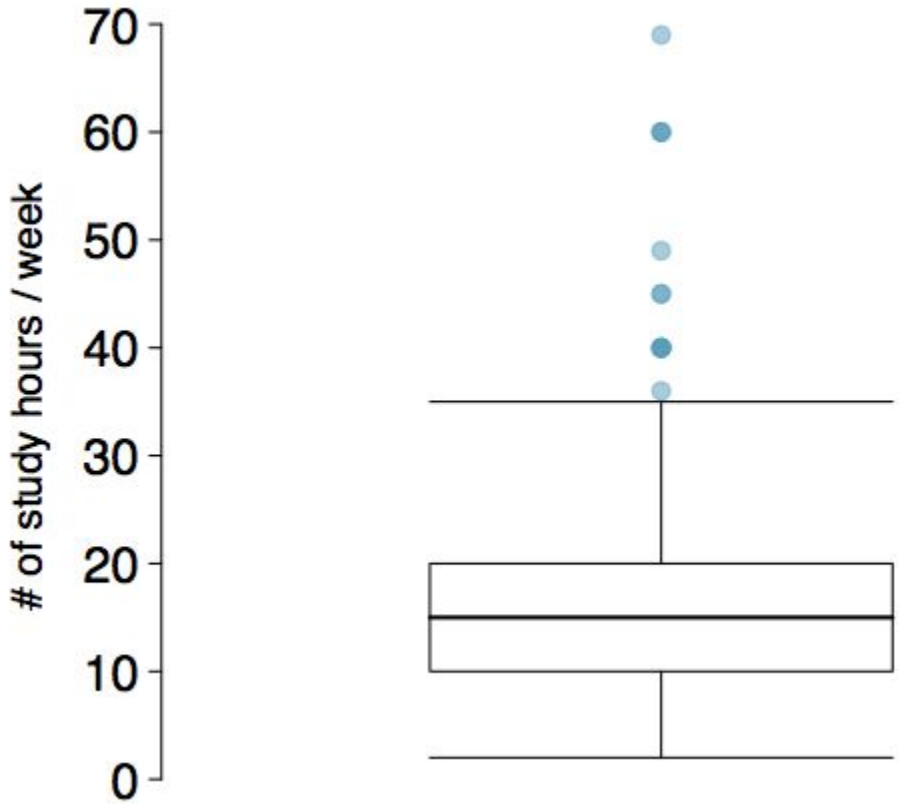

The box in a *box plot* represents the middle 50% of the data, and the thick line in the box is the median.

Anatomy of a Box Plot

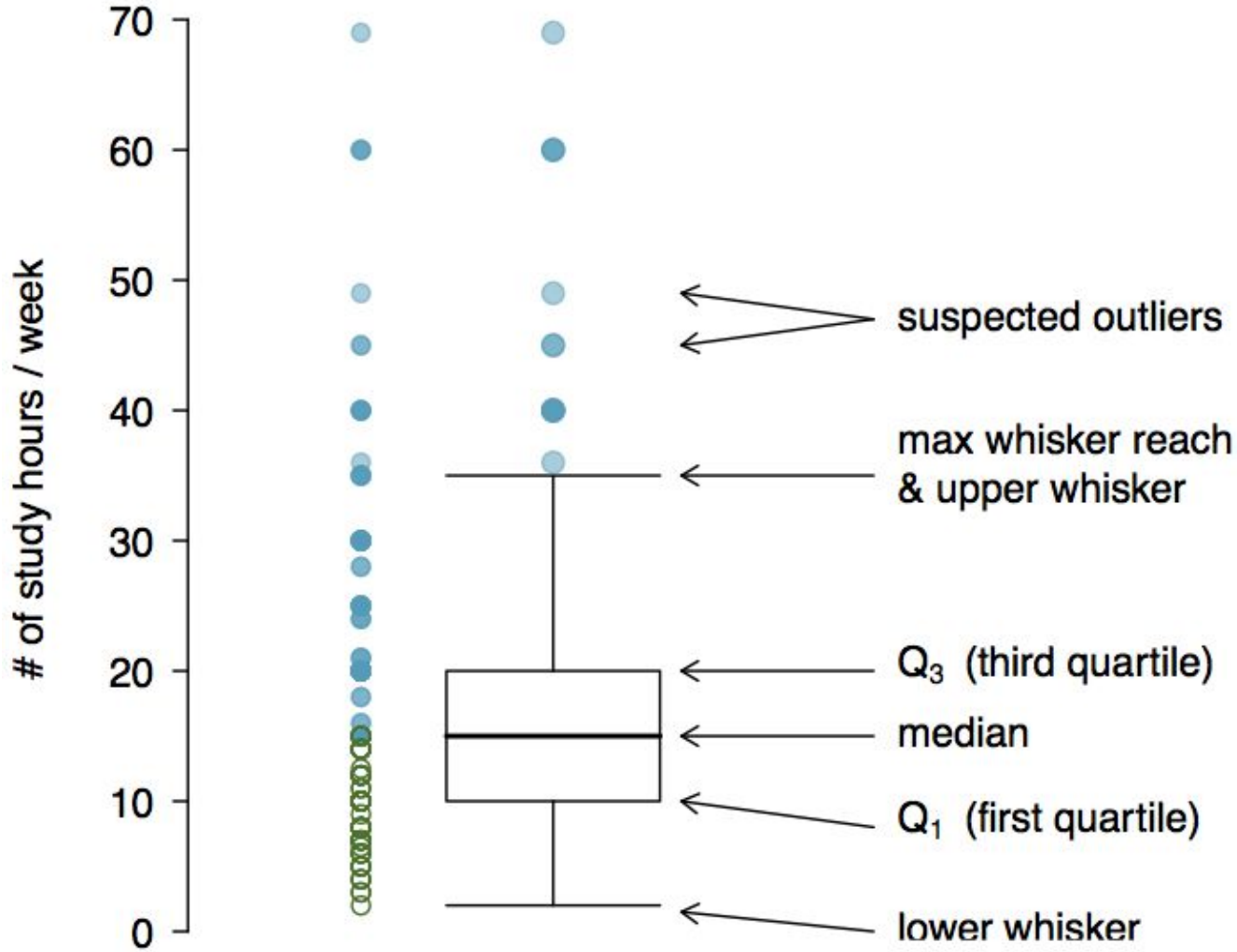

Whiskers and Outliers

Whiskers of a box plot can extend up to 1.5 x IQR away from the quartiles.

max upper whisker reach = Q3 + 1.5 x IQR

max lower whisker reach = Q1 - 1.5 x IQR

IQR: 20 - 10 = 10

max upper whisker reach = 20 + 1.5 x 10 = 35

max lower whisker reach = 10 - 1.5 x 10 = -5

A potential *outlier* is defined as an observation beyond the maximum reach of the whiskers. It is an observation that appears extreme relative to the rest of the data.

Outliers (cont.)

Why is it important to look for outliers?

- Identify extreme skew in the distribution.
- Identify data collection and entry errors.
- Provide insight into interesting features of the data.

Extreme Observations

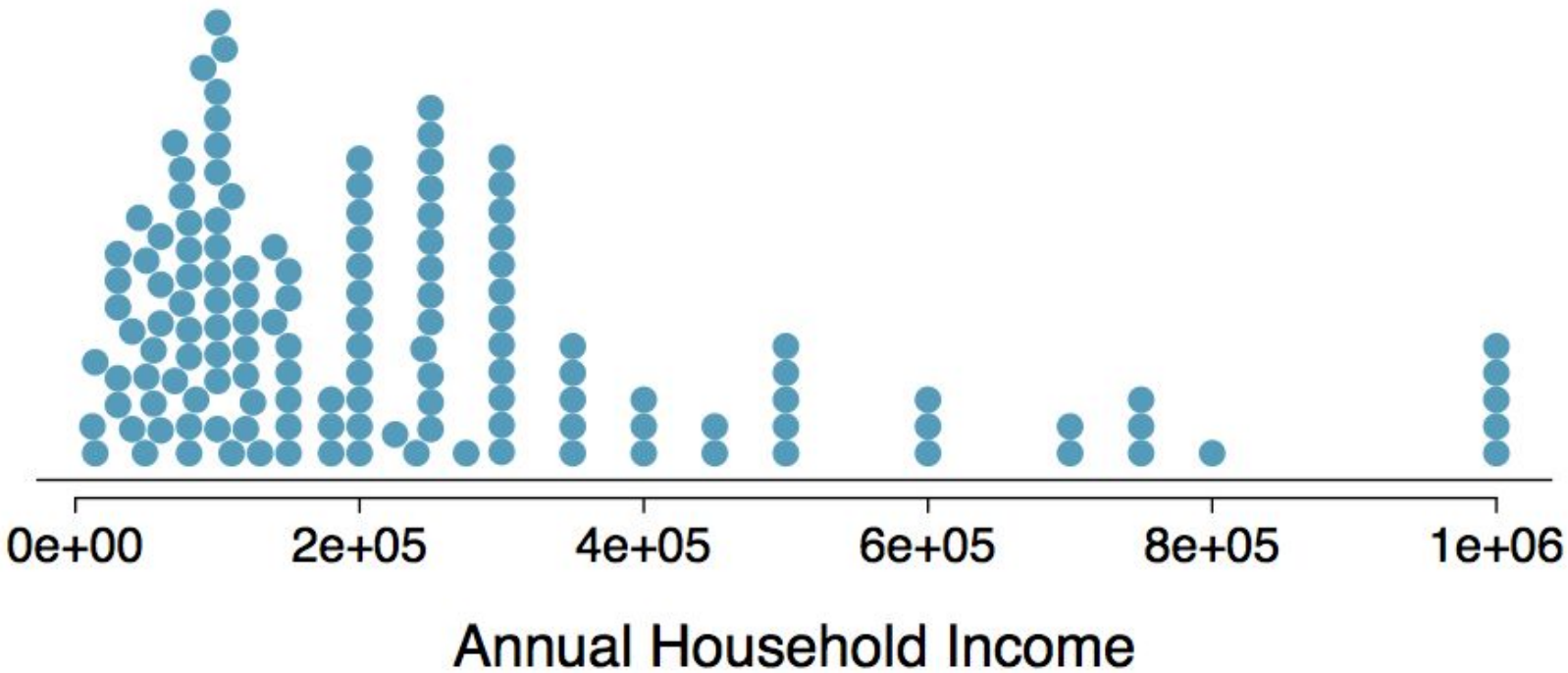

How would sample statistics such as mean, median, SD, and IQR of household income be affected if the largest value was replaced with $10 million? What if the smallest value was replaced with $10 million?

Robust Statistics

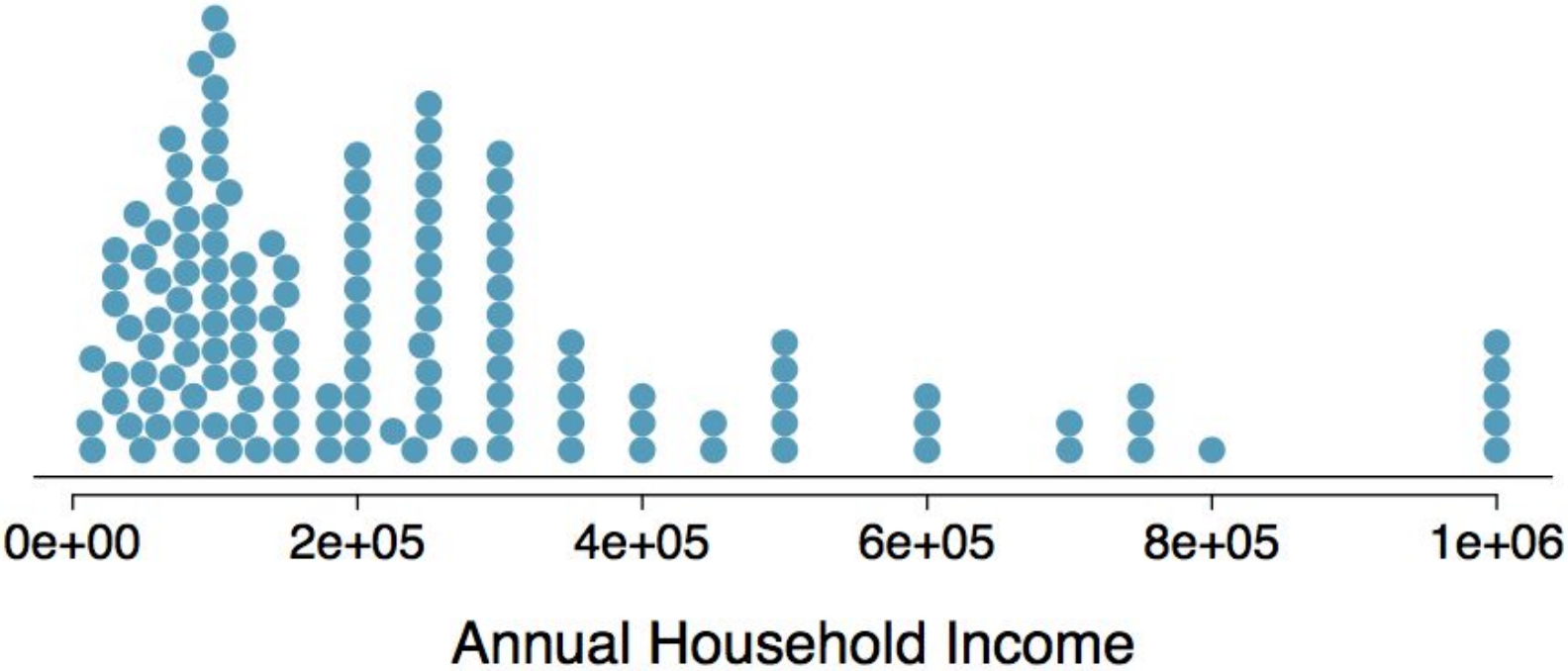

	robust		not robust	
scenario	median	IQR	$\bar{x}$	s
original data	190K	200K	245K	226K
move largest to $10 million	190K	200K	309K	853K
move smallest to $10 million	200K	200K	316K	854K

Robust Statistics

Median and IQR are more robust to skewness and outliers than mean and SD. Therefore,

- for skewed distributions it is often more helpful to use median and IQR to describe the center and spread
- for symmetric distributions it is often more helpful to use the mean and SD to describe the center and spread

If you would like to estimate the typical household income for a student, would you be more interested in the mean or median income?

Median

Mean vs. Median

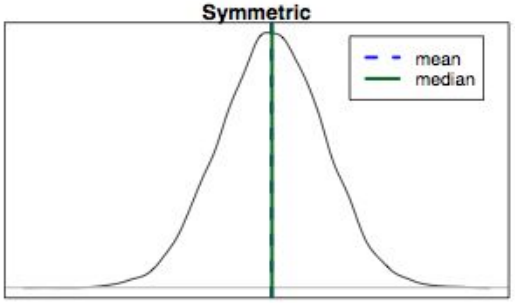

If the distribution is symmetric, center is often defined as the mean: mean ~ median

If the distribution is skewed or has extreme outliers, center is often defined as the median

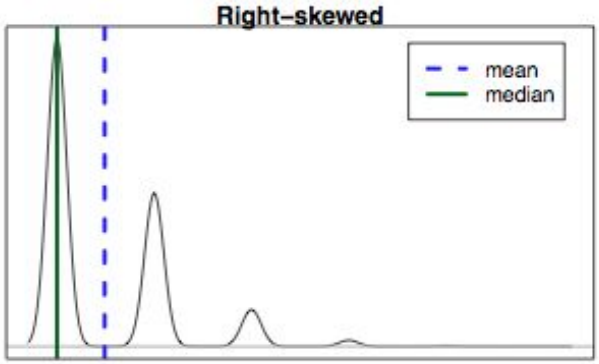

- Right-skewed: mean > median

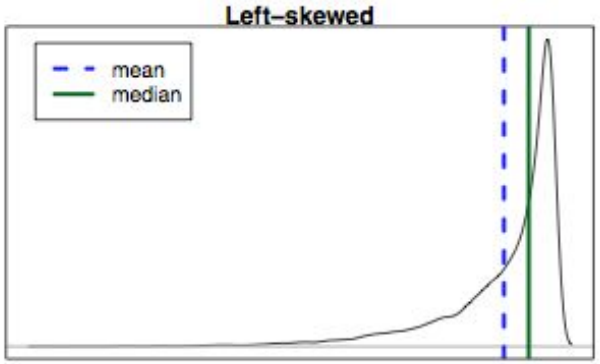

- Left-skewed: mean < median

Practice

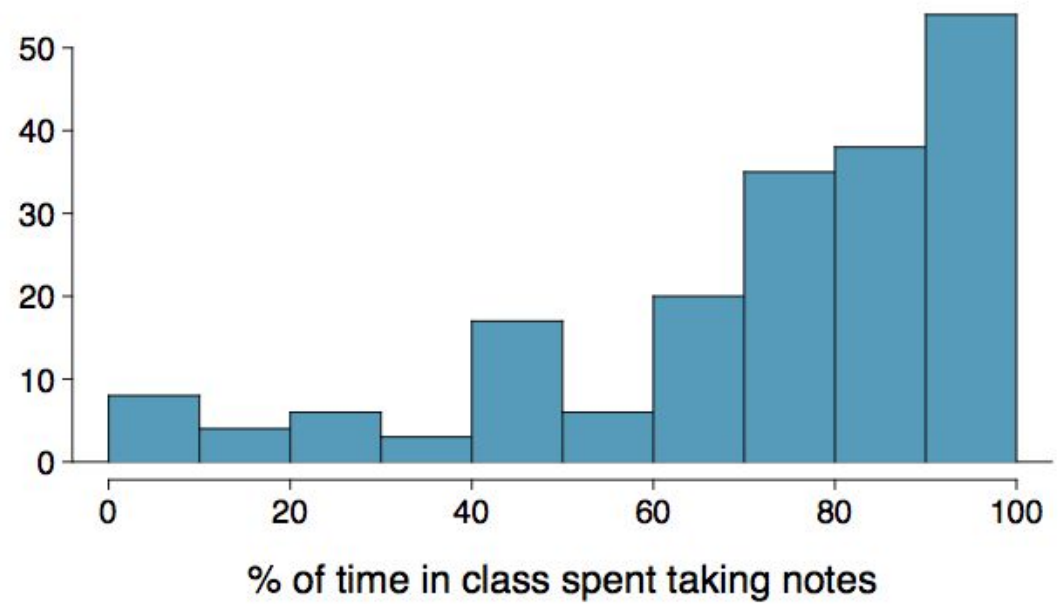

Which is most likely true for the distribution of percentage of time actually spent taking notes in class versus on Facebook, Twitter, etc.?

(a) mean > median

(b) mean ~ median

(c) mean < median

(d) impossible to tell

Practice

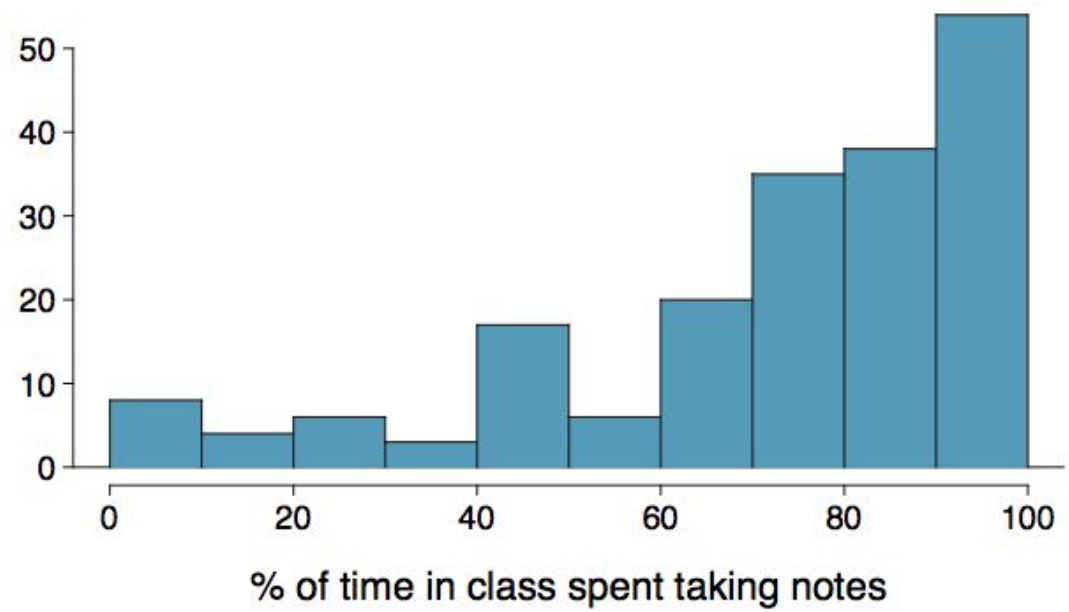

Which is most likely true for the distribution of percentage of time actually spent taking notes in class versus on Facebook, Twitter, etc.?

median: 80%

mean: 76%

(a) mean > median

(b) mean ~ median

(c) mean < median

(d) impossible to tell

Extremely Skewed Data

When data are extremely skewed, transforming them might make modeling easier. A common transformation is the log transformation.

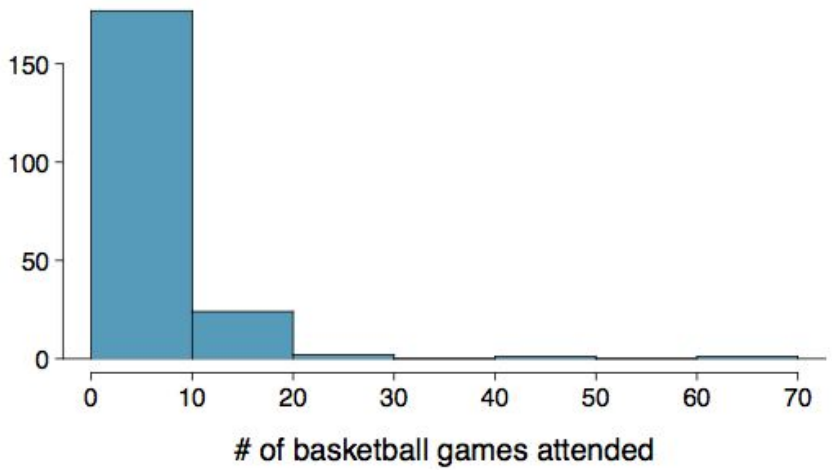

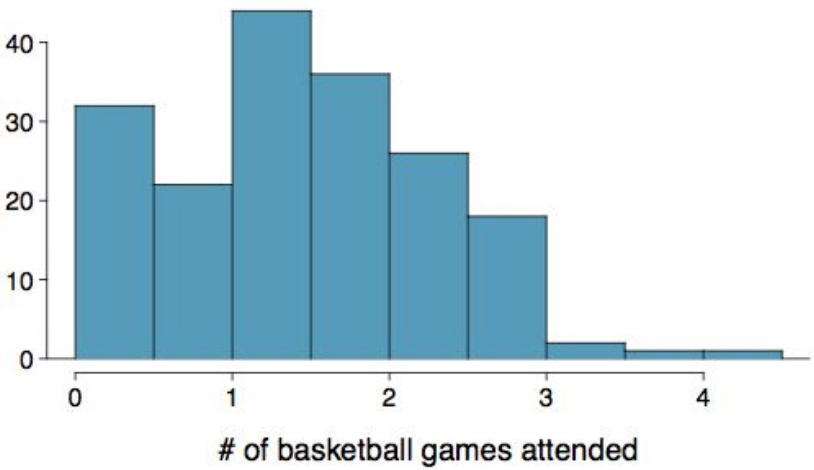

The histograms on the left shows the distribution of number of basketball games attended by students. The histogram on the right shows the distribution of log of number of games attended.

Pros and Cons of Transformations

- Skewed data are easier to model with when they are transformed because outliers tend to become far less prominent after an appropriate transformation.

# of games	70	50	25	...
# of games	4.25	3.91	3.22	...

- However, results of an analysis might be difficult to interpret because the log of a measured variable is usually meaningless.

What other variables would you expect to be extremely skewed?

Salary, housing prices, etc.

Derivative of slides developed by Mine Çetinkaya-Rundel of OpenIntro.
Translated from LaTeX to Google Slides by Curry W. Hilton of OpenIntro.
The slides may be copied, edited, and/or shared via the
CC BY-SA license